Count by Fours

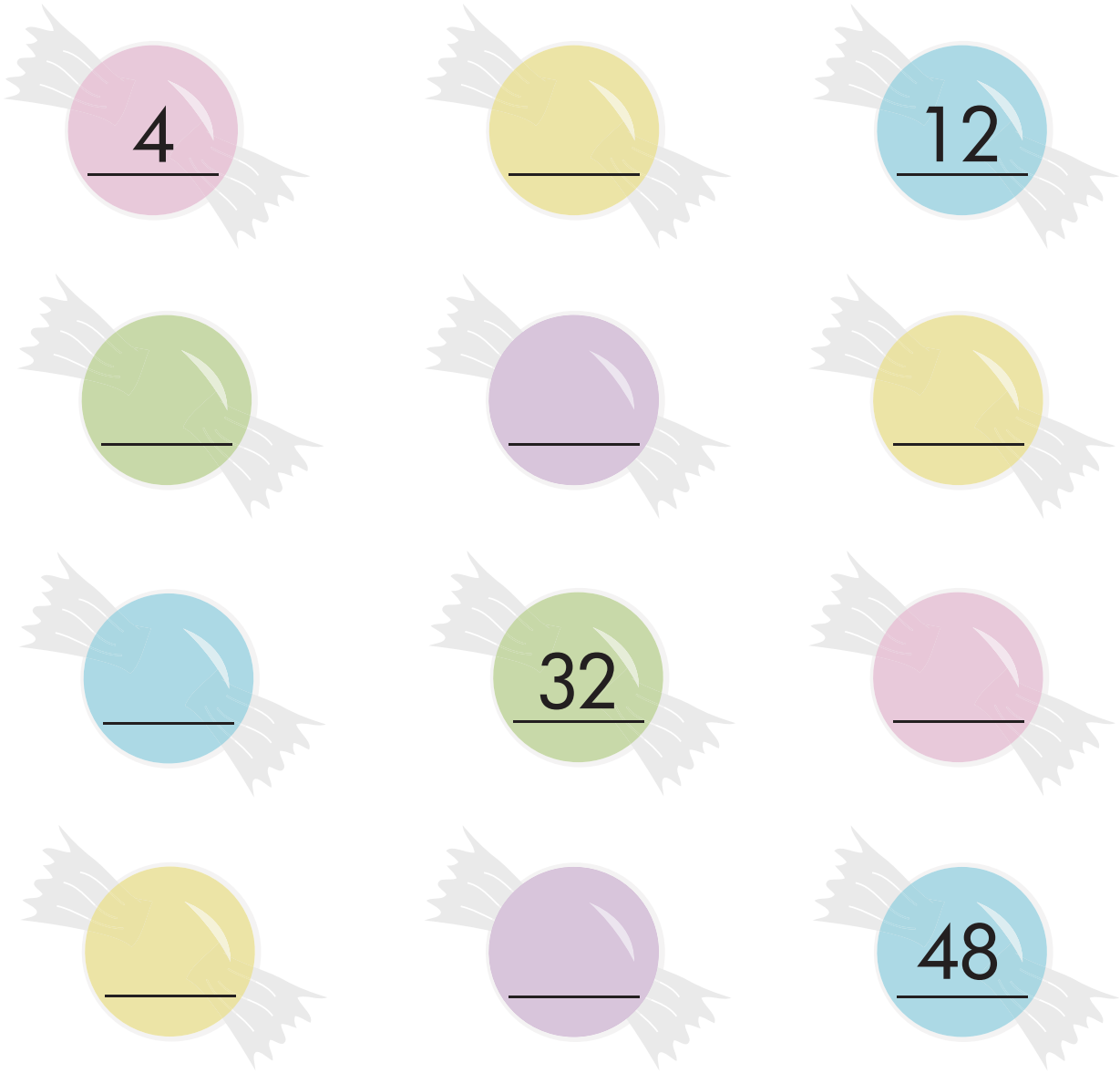

Fill in the missing numbers on the pieces of candy.

If there were four more pieces of candy, what number would be on the last piece of candy?

Copyright 2008-2009 Education.com

Created by : education.com
www.education.com/worksheets